Perimeter of Squares and Rectangles
Find Perimeter of Squares and Rectangles
Math Worksheet 1

Name:_____

Find the perimeter of the following squares and rectangles.

1.

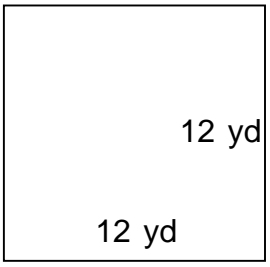

_____

2.

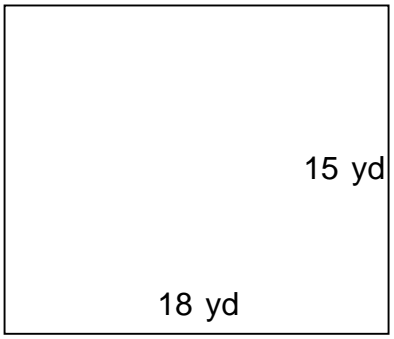

_____

3.

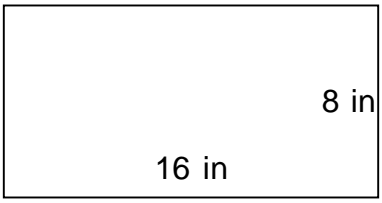

_____

4.

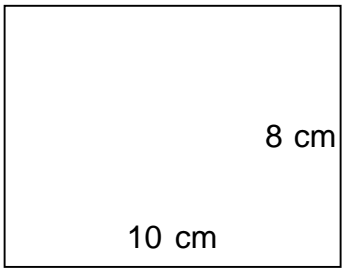

_____

5.

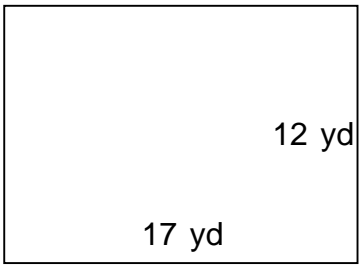

_____

6.

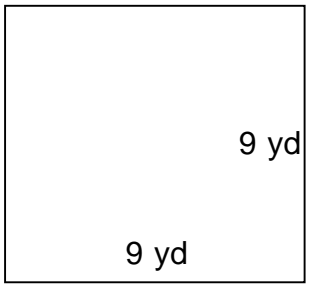

_____

7.

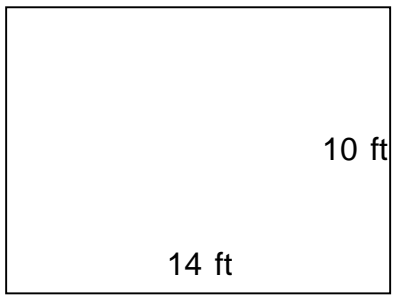

_____

8.

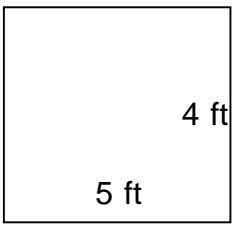

_____

9.

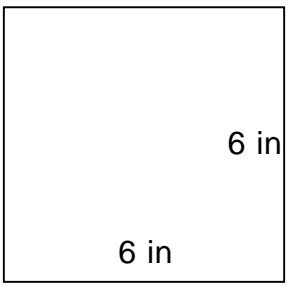

_____

All rights reserved 2018. www.worksheetsdirect.com

Perimeter of Squares and Rectangles
Find Perimeter of Squares and Rectangles
Math Worksheet 1

Name:_____

Find the perimeter of the following squares and rectangles.

1.

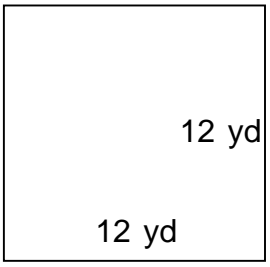

P = 48 yd

2.

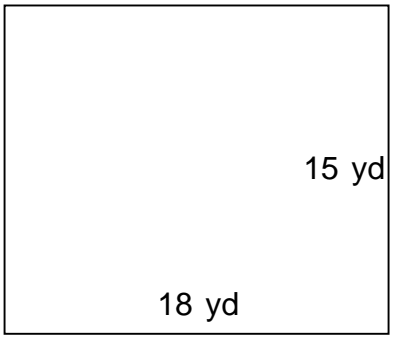

P = 66 yd

3.

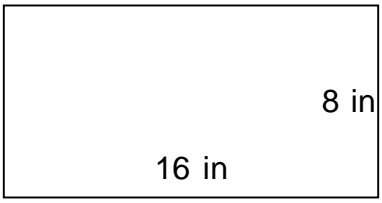

P = 48 in

4.

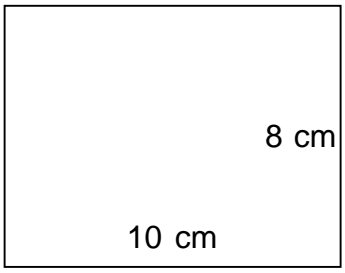

P = 36 cm

5.

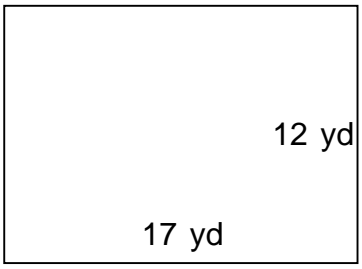

P = 58 yd

6.

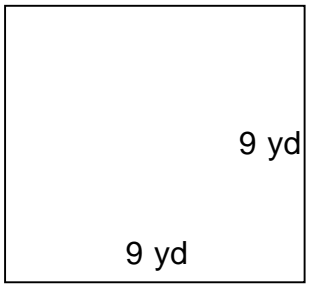

P = 36 yd

7.

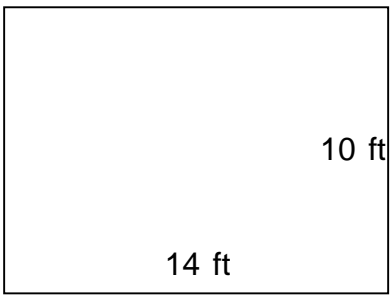

P = 48 ft

8.

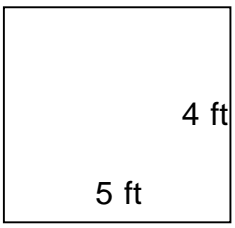

P = 18 ft

9.

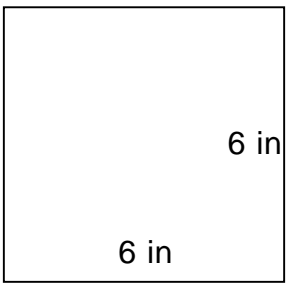

P = 24 in

All rights reserved 2018. www.worksheetsdirect.com